Menoufia University Faculty of Engineering, Shebin El-Kom Architecture Department Final Examination ,٢٠١٥-٢٠١٦ Date of Exam: ٥/٦ / ٢٠١٦	جامعة المنوفية	Subject :Theory of Structures ١ Code: CVE١٢٧ Year : First Architecture Time Allowed : ٣ hours Total Marks : ٥٠ marks

Allowed tables and charts (None)

Answer the following questions

Question ١

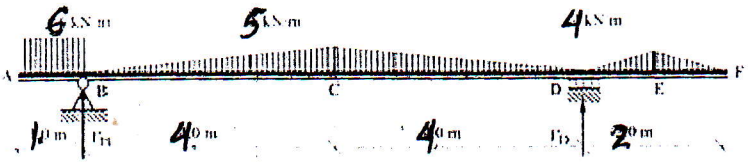

(١٥ marks)

Find the internal force diagram for the following statically determinate beam .

Fig. ١

Question ٢

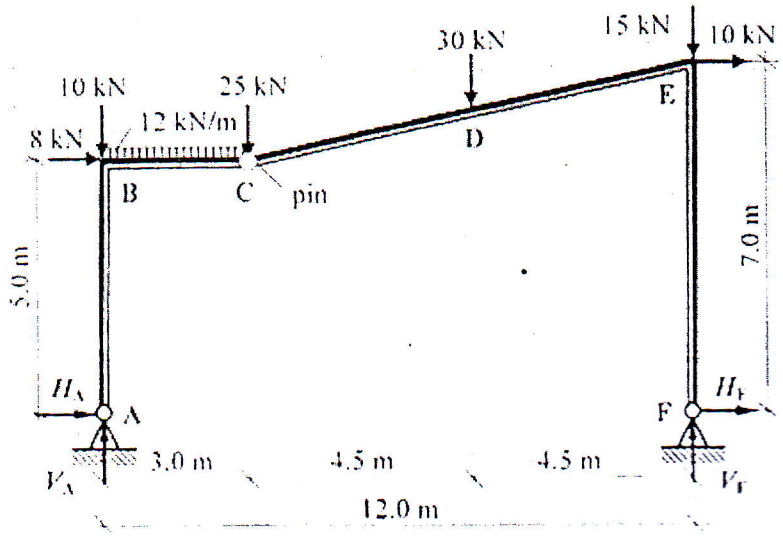

(٢٠ marks)

The frame is statically determinate, rigid-jointed frame are indicated in Problem Fig. ٢ , for the loading given

i) determine the support reactions a

ii) sketch the axial load, shear force and bending moment diagrams.

Fig. (٢)

Question ٣

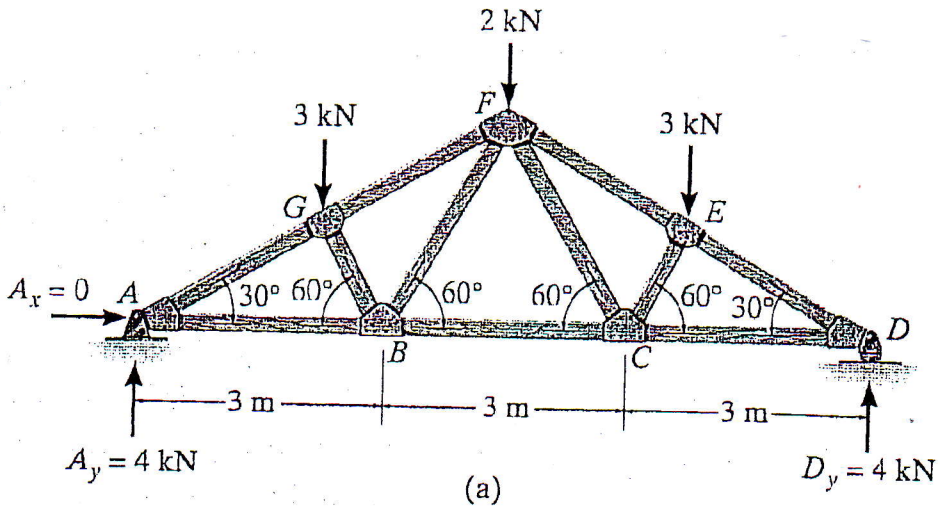

Fig 3

(١٥ marks)

Determine the force in each member of the roof truss shown in Fig. 3. State whether the members are in tension or compression. The reactions at the supports are given.